Poultry Level 1 Test

True or False

Mark the questions on the following screens as True or False.

1) The term "poultry" only refers to chickens and turkeys.
   a) True
   b) False

2) In chickens, the small opening on each side of the head at the top of the ear lobes are called the ears.
   a) True
   b) False

3) A bantam may be a miniature of a large breed bird.
   a) True
   b) False

4) The fleshy red portion at the top of the chicken's head is called the wattle.
   a) True
   b) False

5) With the exception of laying hens, you can tell how well you care for your bird by their general physical appearance.
   a) True
   b) False

6) Most domestic poultry is raised for egg and/or meat consumption.
   a) True
   b) False

7) The uppermost curving pair of long feathers in a tail of a mature male chicken are called the sickles.
   a) True
   b) False

8) Brown eggs cost more in grocery stores because they have more food value.
   a) True
   b) False

9) A goose is a female and a gander is a male.
   a) True
   b) False

Poultry Level 1 Test

Multiple Choice

Read the sentences for each question on the following screens and select the best answer.

10) A male chicken under 1 year of age is a:
    a) Pullet
    b) Cock
    c) Cockerel

11) The incubation period for standard breed chickens is:
    a) 33 days
    b) 21 days
    c) 28 days

12) A female chicken under 1 year for exhibition purposes is a:
    a) Cockerel
    b) Pullet
    c) Hen

13) Normal shell color of a chicken egg is:
    a) White
    b) Brown
    c) Blue
    d) Green
    e) All of the Above

14) The largest feathers on a chicken wing are called:
    a) Primaries
    b) Bow
    c) Secondaries

15) The most common type of bird disease is:
    a) Intestinal
    b) Respiratory
    c) Blood borne

Poultry Level 1 Test

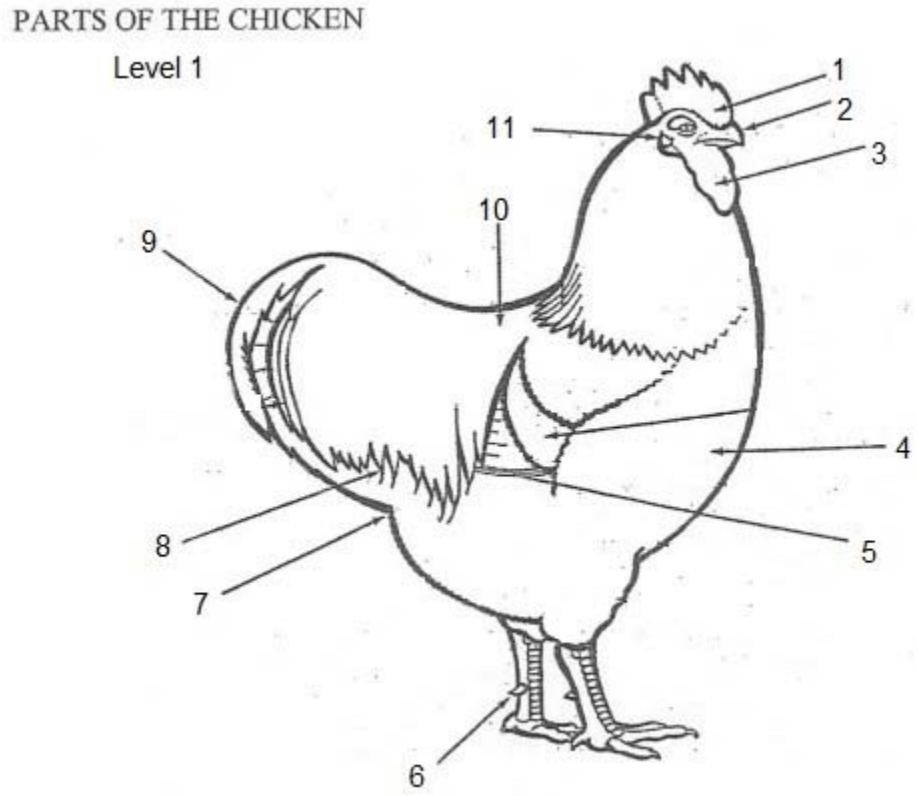

Parts of a Male Chicken
Identify the parts of the Chicken on the next screen.
Use the number to the right of the answer box to locate the part on the diagram.
Select the letter of the correct answer from the list to the right.

16) _____ 1
17) _____ 2
18) _____ 3
19) _____ 4
20) _____ 5
21) _____ 6
22) _____ 7
23) _____ 8
24) _____ 9
25) _____ 10
26) _____ 11

a) Spur
b) Wattles
c) Saddle Feathers
d) Back
e) Breast
f) Ear
g) Sickles
h) Beak
i) Vent
j) Comb
k) Primaries

Poultry Level 1 Test

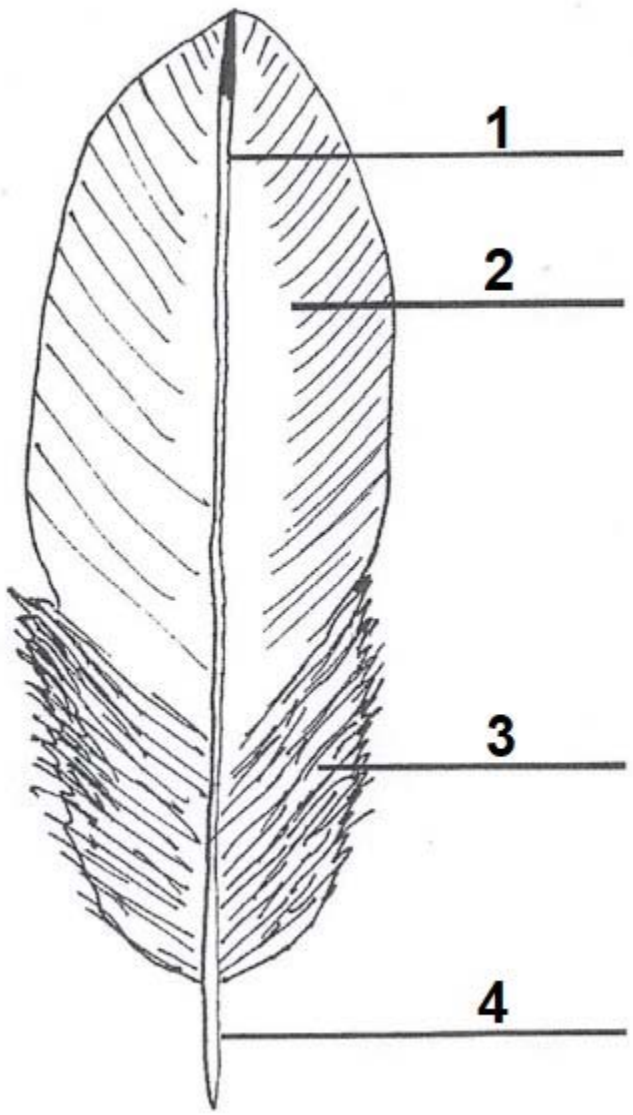

Parts of a Feather
Identify the parts of a Feather on the next screen.
Use the number to the right of the answer box to locate the part on the diagram.
Select the letter of the correct answer from the list to the right.

27) _____ 1
28) _____ 2
29) _____ 3
30) _____ 4

a) Web
b) Quill
c) Shaft
d) Undercolor

Poultry Level 1 Test

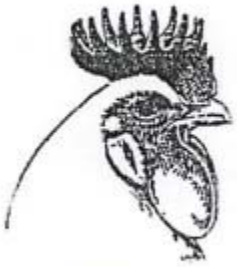

1

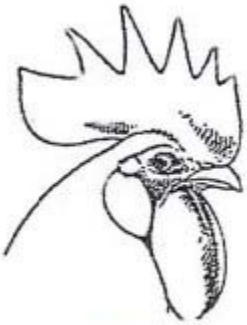

2

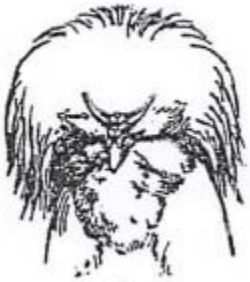

3

31) _____ 1
32) _____ 2
33) _____ 3

a) V Comb
b) Buttercup
c) Single

Poultry Level 2 Test

True or False

Mark the questions on the following screens as True or False.

1) The term "poultry" refers to all fowl including chickens, ducks, geese, and turkeys.
    a) True
    b) False

2) The breeds of duck are divided into four classes based on weight.
    a) True
    b) False

3) Candling is something that is done to determine if a hen's egg is fertile or infertile.
    a) True
    b) False

4) The egg tooth is list by a chick several days after it is hatched.
    a) True
    b) False

5) Most absorption of nutrients of food eaten by birds is done in the crop.
    a) True
    b) False

6) Scaly leg is a common problem in birds.
    a) True
    b) False

7) In chickens, fertilization occurs about 24 hours before the egg is actually laid.
    a) True
    b) False

8) Single Combed Feathered Legged is one of the standard bantam classes.
    a) True
    b) False

9) The APA uses the American Standard of Perfection, the ABA uses the Bantam Standard.
    a) True
    b) False

10) Birds shown for meat production are usually 6 -7 months old.
    a) True
    b) False

Poultry Level 2 Test

11) Pullets generally begin to lay between 22 - 24 weeks of age.
    a) True
    b) False

12) What a chicken eats has no effect on the color of the yolk.
    a) True
    b) False

13) The term RCCL stands for Rose Comb Clean Legged.
    a) True
    b) False

Multiple Choice

Read the sentences for each question on the following screens and select the best answer.

14) A capon is a male chicken that has been:
    a) Dubbed
    b) De-spurred
    c) Castrated

15) We candle eggs to check for:
    a) Fertility of the egg
    b) Cracks in the egg
    c) Both

16) A male goose is called a:
    a) Gander
    b) Goose
    c) Drake

17) The nutritional difference between white and brown eggs is:
    a) Nothing
    b) Protein difference
    c) Calcium difference

18) Which duck breed has an egg incubation period of 35 days?
    a) Muscovy
    b) Runner
    c) Mallard

Poultry Level 2 Test

19) Usually how old is a chicken before it starts laying?
    a) 6 weeks
    b) 6 months
    c) 6 years

20) What are you doing by removing the comb, ear lobes, and wattles?
    a) Docking
    b) Trimming
    c) Dubbing

21) Chickens have beaks. What do ducks have?
    a) Beaks also
    b) Lips
    c) Bills

Poultry Level 2 Test

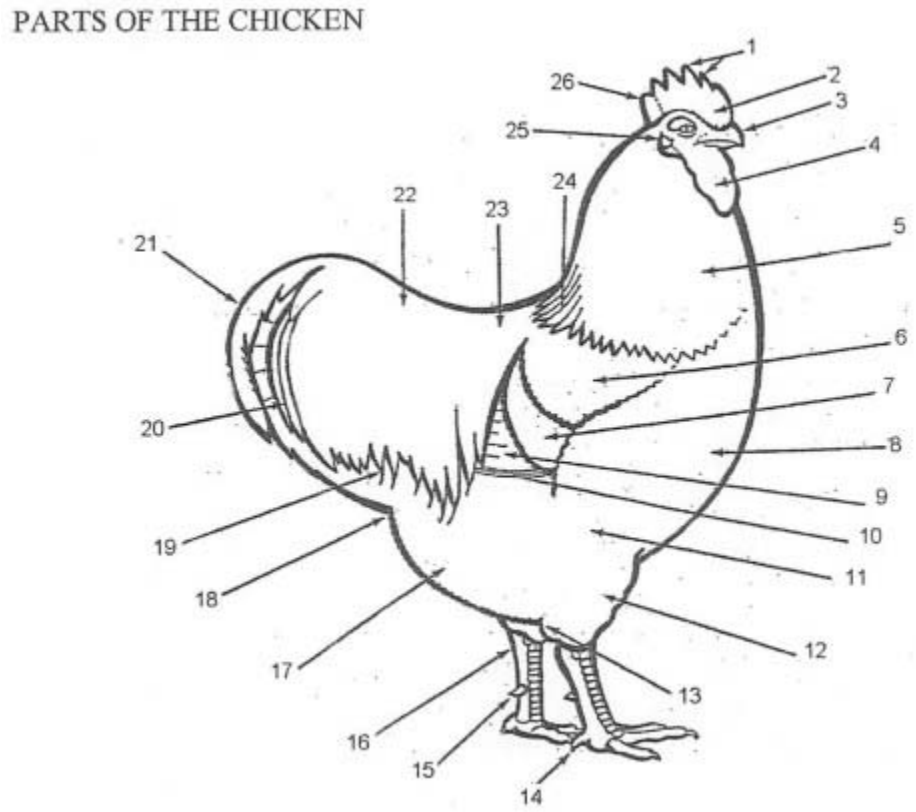

Parts of a Male Chicken

Identify the parts of the Male Chicken on the next screen.
Use the number to the right of the answer box to locate the part on the diagram.
Select the letter of the correct answer from the list to the right.

22) _____ 1
23) _____ 2
24) _____ 3
25) _____ 4
26) _____ 5
27) _____ 6
28) _____ 7
29) _____ 8
30) _____ 9
31) _____ 10
32) _____ 11
33) _____ 12
34) _____ 13
35) _____ 14
36) _____ 15
37) _____ 16
38) _____ 17
39) _____ 18
40) _____ 19
41) _____ 20

a) Vent
b) Wing Bow
c) Comb
d) Fluff
e) Breast
f) Wattles
g) Saddle
h) Body
i) Ear
j) Sickles
k) Lesser Sickles
l) Saddle Feathers
m) Back
n) Blade
o) Shank
p) Cape
q) Spur
r) Hock
s) Claw
t) Hackle

Poultry Level 2 Test

42) _____ 21
43) _____ 22
44) _____ 23
45) _____ 24
46) _____ 25
47) _____ 26

u) Secondaries
v) Wing Bar
w) Points
x) Thigh
y) Primaries
z) Beak

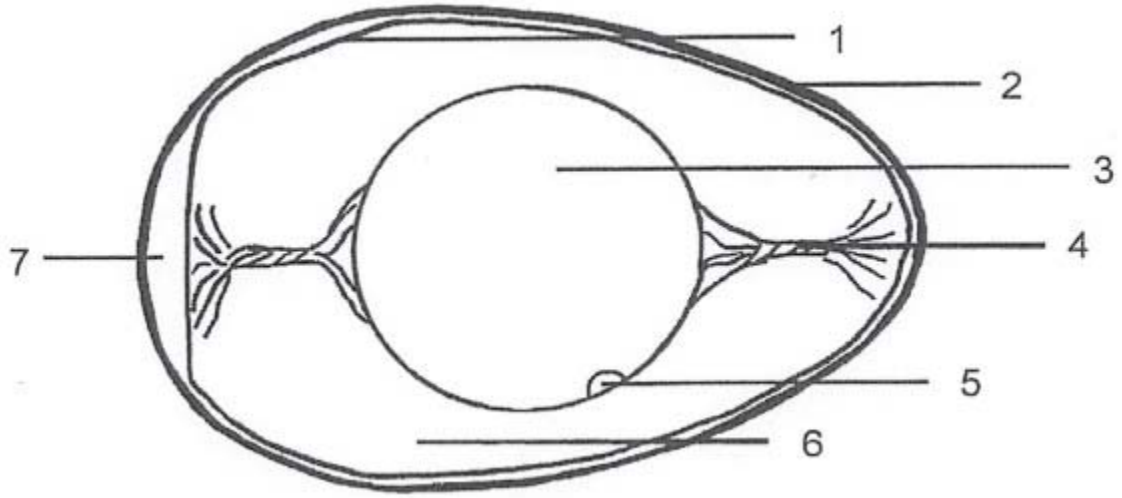

Parts of the Egg

Identify the parts of the Egg on the next screen.
Use the number to the right of the answer box to locate the part on the diagram.
Select the letter of the correct answer from the list to the right.

48) _____ 1
49) _____ 2
50) _____ 3
51) _____ 4
52) _____ 5
53) _____ 6
54) _____ 7

a) Cuticle
b) Yolk
c) Albumen
d) Chalaza
e) Air Cell
f) Shell
g) Germinal disc

Poultry Level 2 Test

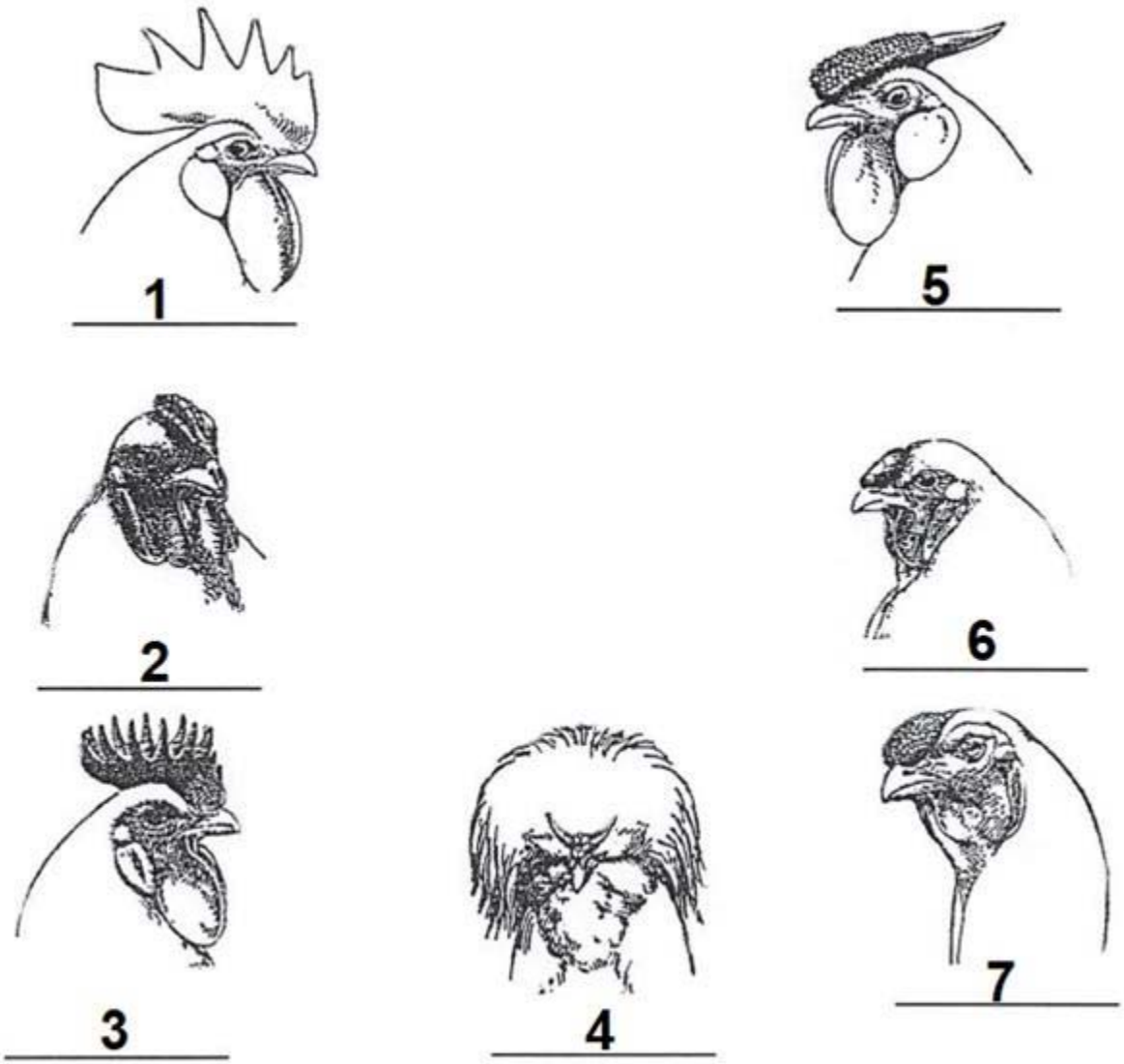

Comb Identification

Identify the Comb types on the next screen.
Use the number to the right of the answer box to locate the part on the diagram.
Select the letter of the correct answer from the list to the right.

55) _____ 1
56) _____ 2
57) _____ 3
58) _____ 4
59) _____ 5
60) _____ 6
61) _____ 7

a) Single Comb
b) Strawberry Comb
c) Rose Comb
d) V Comb
e) Buttercup Comb
f) Pea Comb
g) Cushion Comb

Poultry Level 3 Test

1) The breed of the bird with a squirrel tail is Japanese or Serama.
    a) True
    b) False

2) The breed of the bird with a cushion comb is Chantecler.
    a) True
    b) False

3) The breed of bird with a strawberry comb is Holland.
    a) True
    b) False

4) The breed of bird with sails on their wings is Mandarin.
    a) True
    b) False

5) A breed of bird where multiple spurs are wanted is Leghorn.
    a) True
    b) False

6) If a Belgian Bearded D'Uccle is missing its beard, it is a booted.
    a) True
    b) False

7) The breed of bird with a snood is called a turkey.
    a) True
    b) False

Multiple Choice

Read the sentences for each question on the following screens and select the best answer.

8) Which one is not in the <u>Bantam Standard</u>?
    a) Chickens
    b) Ducks
    c) Geese

9) In the <u>Bantam Standard</u>, how many bantam classes are there?
    a) 5
    b) 6
    c) 7

Poultry Level 3 Test

10) What is another word for the keel bone?
    a) the Shank
    b) the Sternum
    c) the Uropigium

11) Which class is not a large fowl class?
    a) European
    b) Asiatic
    c) Continental

12) Which bird has mulberry skin?
    a) Sumatra
    b) Silkie
    c) Both

13) Which one of these is not a comb type?
    a) Strawberry
    b) Daffodil
    c) Rose

14) A dewlap can be found on the female version of this breed:
    a) Brahma
    b) Cochin
    c) Langshan

15) Which of these is not a Goose class?
    a) Large Geese
    b) Medium Geese
    c) Light Geese

16) Which one of these is not an All Other Standard Breeds sub-class?
    a) French
    b) Oriental
    c) Miscellaneous

Poultry Level 3 Test

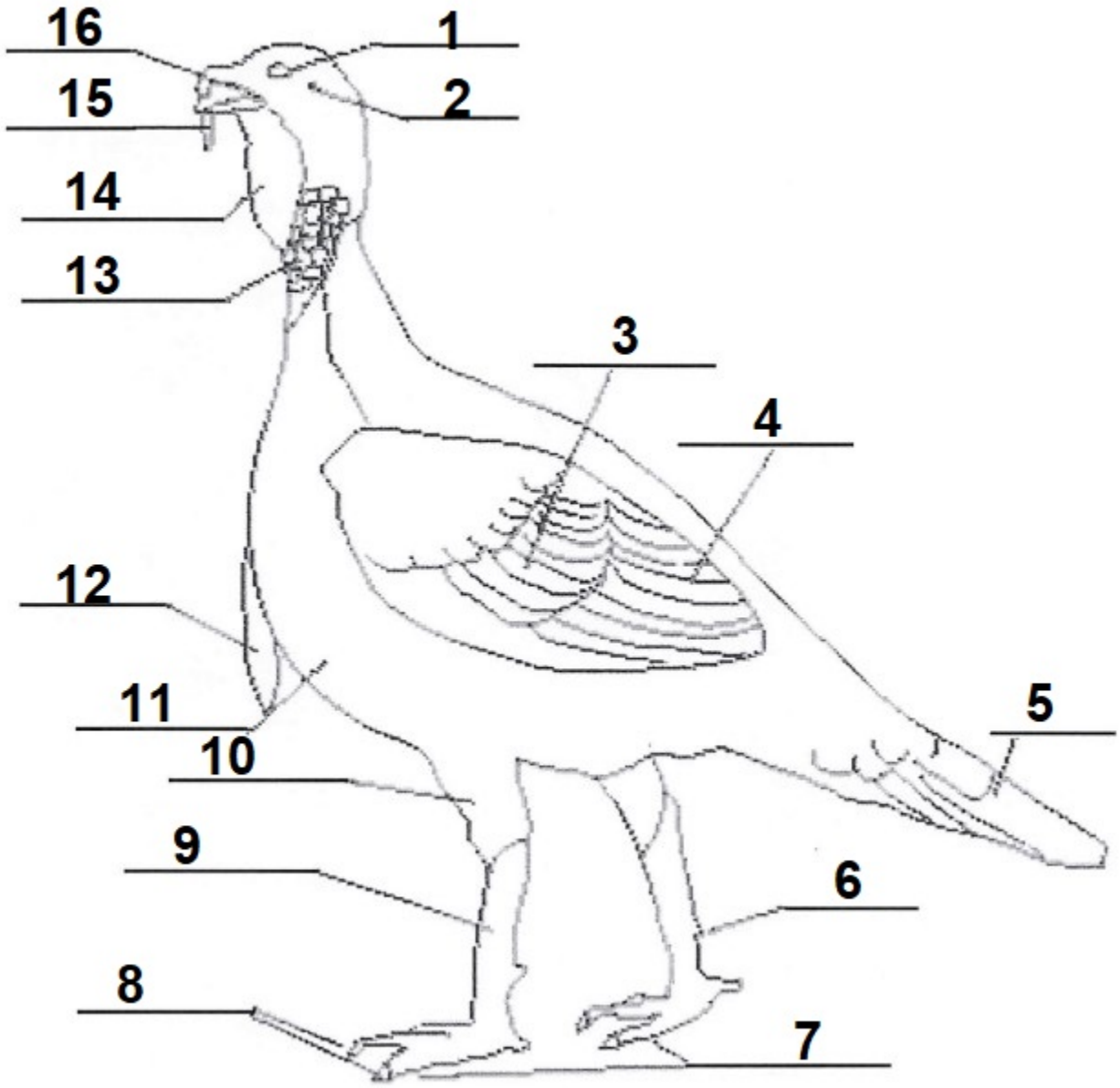

Parts of a Male Turkey (Tom)

Identify the parts of the male Turkey on the next screen.
Use the number to the right of the answer box to locate the part on the diagram.
Select the letter of the correct answer from the list to the right.

17) _____ 1
18) _____ 2
19) _____ 3
20) _____ 4
21) _____ 5
22) _____ 6
23) _____ 7
24) _____ 8

a) Carunches
b) Wing Covers
c) Beard
d) Snood
e) Toenails
f) Shank
g) Nostril
h) Ear opening

Poultry Level 3 Test

25) _____ 9
26) _____ 10
27) _____ 11
28) _____ 12
29) _____ 13
30) _____ 14
31) _____ 15
32) _____ 16

i) Tail
j) Hock
k) Secondary Feathers
l) Eye
m) Toes
n) Breast
o) Spur
p) Throat Wattles

Poultry Level 3 Test

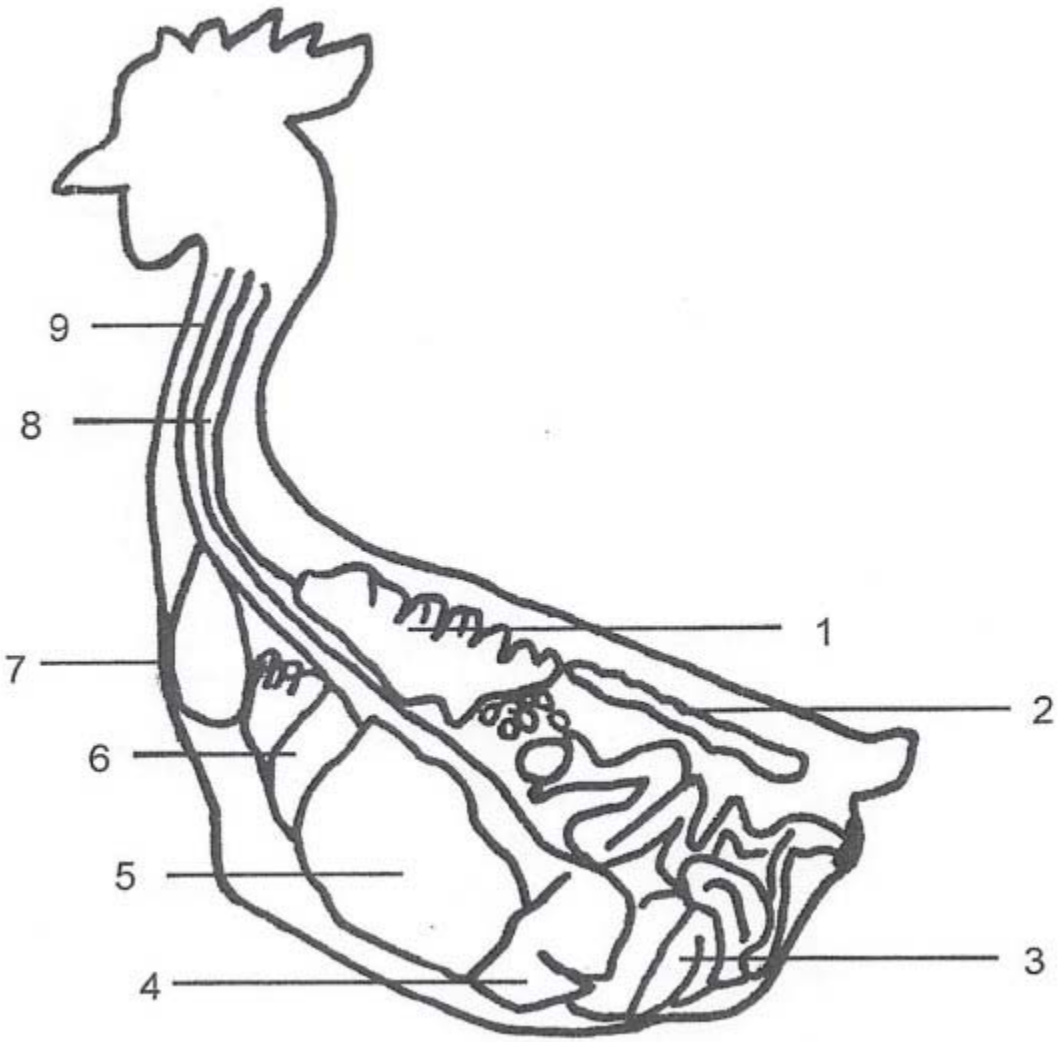

Internal Organs

Identify the Internal Organs on the next screen.
Use the number to the right of the answer box to locate the part on the diagram.
Select the letter of the correct answer from the list to the right.

33) _____ 1
34) _____ 2
35) _____ 3
36) _____ 4
37) _____ 5
38) _____ 6
39) _____ 7
40) _____ 8
41) _____ 9

a) Esophagus
b) Crop
c) Intestine
d) Liver
e) Gizzard
f) Lung
g) Kidney
h) Trachea
i) Heart

Poultry Level 3 Test

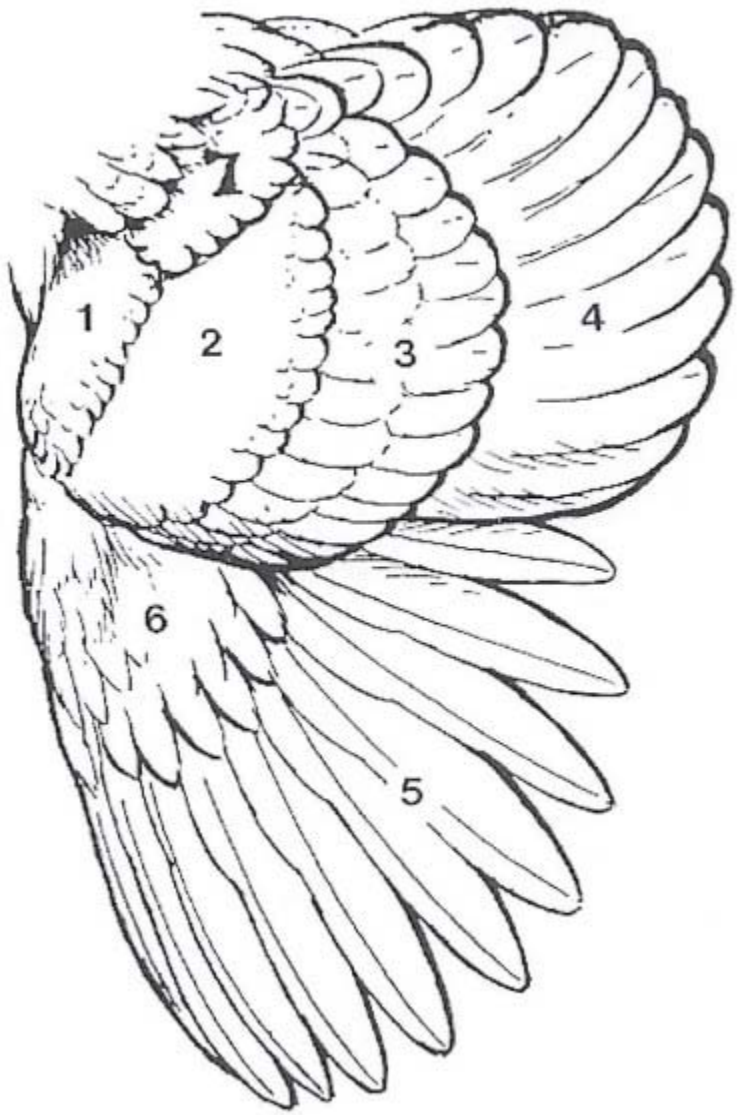

Parts of a Chicken Wing

Identify the parts of a Chicken Wing on the next screen.
Use the number to the right of the answer box to locate the part on the diagram.
Select the letter of the correct answer from the list to the right.

42) _____ 1
43) _____ 2
44) _____ 3
45) _____ 4
46) _____ 5
47) _____ 6
48) _____ 7

a) Front
b) Bow
c) Wing Shoulder
d) Bar
e) Primary Coverts
f) Primaries
g) Secondary

Poultry Level 4 Test

True or False
Mark the questions on the following screens as True or False.

1) The breeds in the Bantam Standard's game bantam class are Old English Game and American Game.
    a) True
    b) False

2) The lightest turkey in the standard is Beltsville White Small.
    a) True
    b) False

3) The heaviest duck in the standard is a Mallard.
    a) True
    b) False

4) The breed of goose with curled feathers is a Sebastopol.
    a) True
    b) False

5) The uropigium is also called the Parson's (or Pope's) nose.
    a) True
    b) False

Poultry Level 4 Test

Variety Identification

Match the variety names to the descriptions on the next screen.

6) _____ Black
7) _____ Blue
8) _____ Self Blue
9) _____ White
10) _____ Birchen
11) _____ Ginger Red

a) The quill and surface of every feather in all sections of the plumage, over the entire body, pure black. The head, hackle, back, saddle, sickles and wing bows of the male should have a rich beetle green sheen. The female should also show some brilliance on the head, hackle, back, cushion and wing bows. Undercolor is dull black.

b) The quill, undercolor and surface of each feather in all sections of the plumage over entire body, pure white. The head, hackle, back, saddle, sickles and wing bows of the male should have a lustrous sheen. The female should show brilliance of feather in the head, hackle, back, cushion and wing bows.

c) White head. Front of Neck and Saddle are white with slender black stripe through middle of each feather, terminating in a point short of its lower extremity, to match hackle. Main tail is black. Sickles and lesser sickles black with brilliant greenish sheen. Coverts brilliant black. Wings mostly black with white wing bows. Coverts brilliant black forming a distinct bar across wing.

d) Head and Back are lustrous red. Hackle and Saddle - lustrous bright orange yellow, free from striping. Front of neck is ginger yellow. Main tail is black, Sickles and Lesser sickles are lustrous black with beetle green sheen. Coverts are lustrous greenish black , laced with red. Wings are rich red with dull black Primaries and ginger red lower wing edges. Breast is ginger red. Undercolor is slate in all sections.

e) Head: Slaty blue. Neck: Hackle - a uniform shade of plain slatty blue clearly and sharply laced with lustrous bluish black. Front of neck- same as breast. Back, wings, breast, body, stern, lower thighs, cushion, tail, and tail coverts are a uniform shade of plain slaty blue clearly and sharply laced with bluish black. Undercolor is uniform slaty blue in all sections.

f) Plumage: entire surface an even shade of light slaty blue, free from mealiness, cloudiness, or mottled appearance. Head, neck and hackle - slightly glossed. Undercolor, similar to basic surface color, free from mealiness or any foreign color.

Poultry Level 4 Test

Short Answer
Please answer the questions on the following screens.
These questions will need to be hand graded, so you will not see your accurate score when you finish this test online.
A 4-H volunteer will grade this section and you will be informed of your score.

12) What are the 4 breeds of bird with pearl eyes?

13) What are the 2 breeds of waterfowl with crests?

14) What are the 5 birds in the American Standard of Perfection with five toes?

15) What 5 chicken breeds with crests in the American Standard of Perfection?

16) What are the 6 birds that have a single and rose comb in the American Standard of Perfection?

17) What are the 5 birds in the American Standard of Perfection that have six points on their single combs?

Poultry Level 4 Test

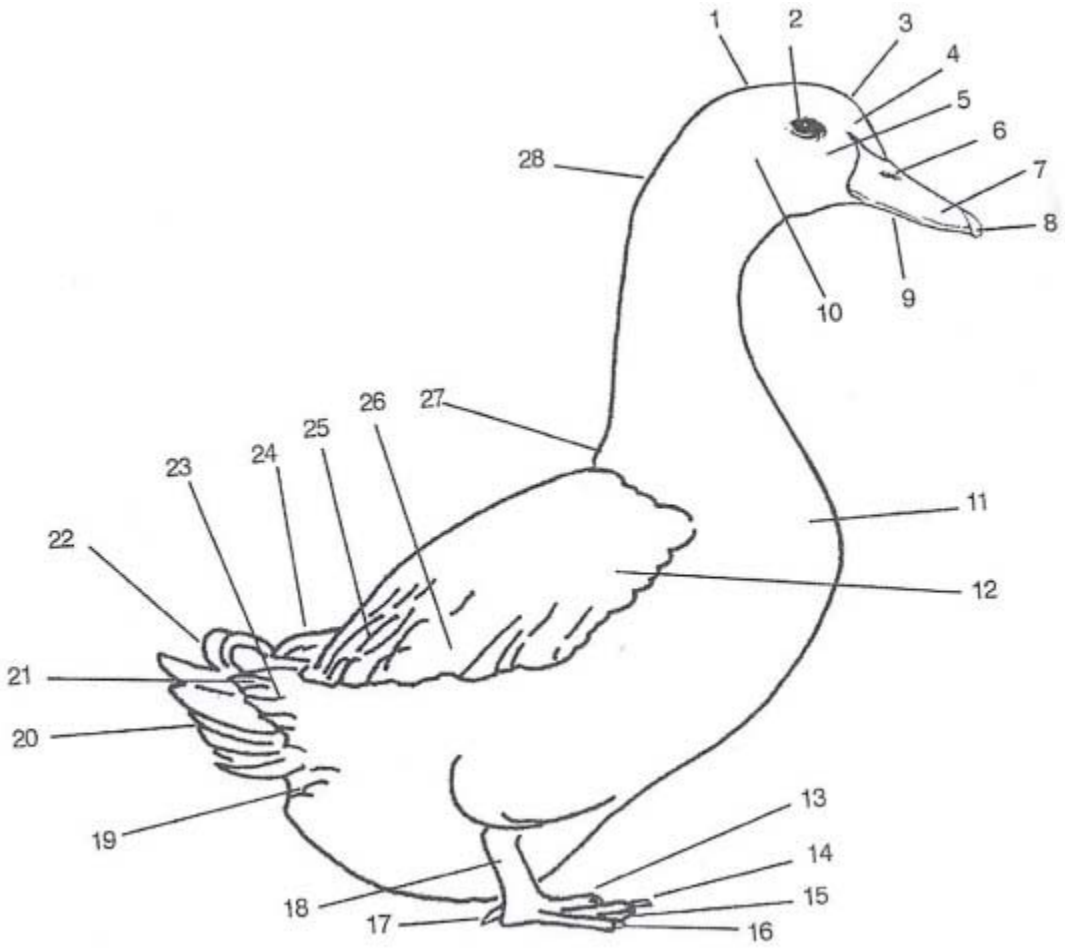

Male Duck Parts

Identify the parts of the Male Duck on the next screen.
Use the number to the right of the answer box to locate the part on the diagram.
Select the letter of the correct answer from the list to the right.

18) _____ 1
19) _____ 2
20) _____ 3
21) _____ 4
22) _____ 5
23) _____ 6
24) _____ 7
25) _____ 8
26) _____ 9
27) _____ 10
28) _____ 11
29) _____ 12
30) _____ 13
31) _____ 14

a) Crown
b) Iris
c) Forehead
d) Face (or Lores)
e) Molar Region
f) Nostril
g) Upper Mandible
h) Bean
i) Lower Mandible
j) Ear Coverts
k) Breast
l) Wing Coverts
m) Inner Toe
n) Middle Toe

Poultry Level 4 Test

32) _____ 15
33) _____ 16
34) _____ 17
35) _____ 18
36) _____ 19
37) _____ 20
38) _____ 21
39) _____ 22
40) _____ 23
41) _____ 24
42) _____ 25
43) _____ 26
44) _____ 27
45) _____ 28

o) Webbing
p) Outer Toe
q) Hind Toe
r) Shank (or Tarsus)
s) Under Tail Coverts
t) Tail Feathers
u) Upper Tail Coverts
v) Sex Feathers
w) Rump
x) Primary Feathers
y) Secondary Feathers
z) Speculum
aa) Mantle
ab) Nape

Poultry Level 4 Test

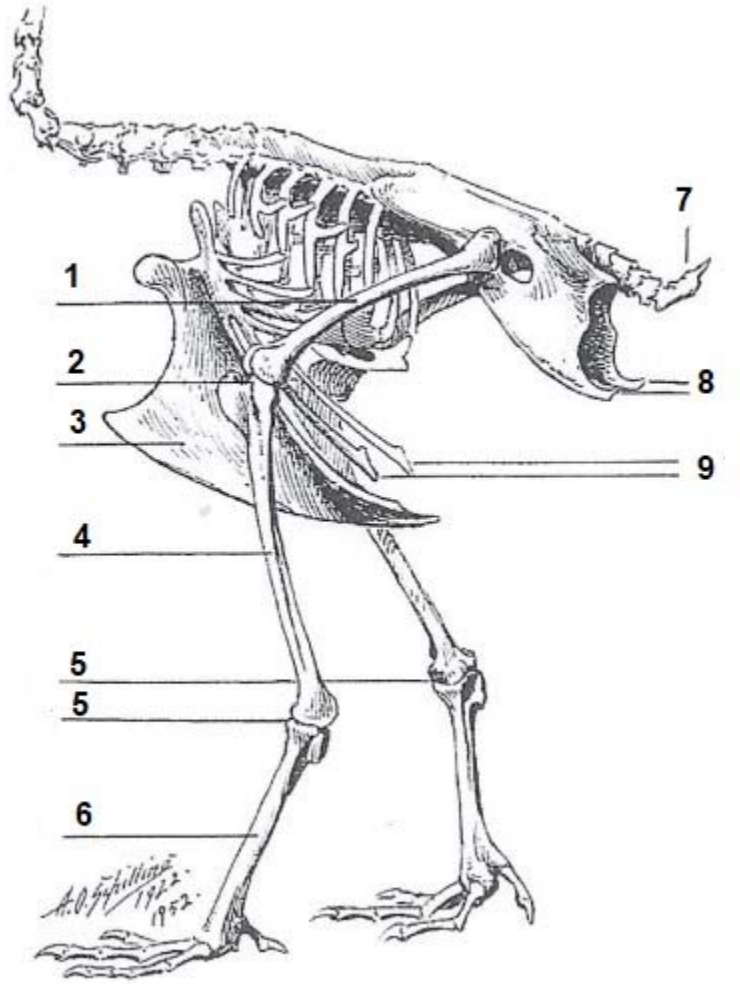

Skeletal Framework of a Fowl

Identify the parts of the Skeletal Framework of a Fowl on the next screen.
Use the number to the right of the answer box to locate the part on the diagram.
Select the letter of the correct answer from the list to the right.

46) _____ 1
47) _____ 2
48) _____ 3
49) _____ 4
50) _____ 5
51) _____ 6
52) _____ 7
53) _____ 8
54) _____ 9

a) Lateral Process of Sternum
b) Pubic Bones
c) Tibia
d) Thigh Joint
e) Hock Joint
f) Uropigium
g) Femur
h) Keel or Breast Bone
i) Shank

Poultry Level 4 Test

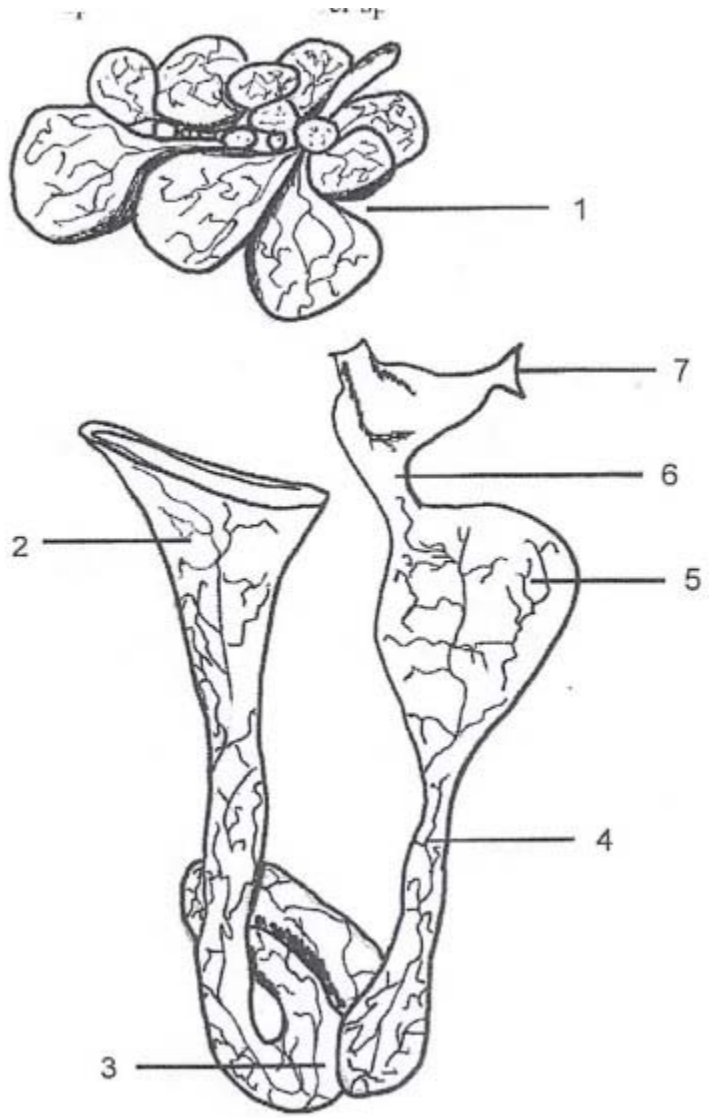

The Female Reproductive System

Identify the parts of the Female Reproductive System on the next screen.
Use the number to the right of the answer box to locate the part on the diagram.
Select the letter of the correct answer from the list to the right.

55) _____ 1
56) _____ 2
57) _____ 3
58) _____ 4
59) _____ 5
60) _____ 6
61) _____ 7

a) Vent
b) Vagina
c) Uterus
d) Infundibulum
e) Magnum
f) Follicle Sac
g) Isthmus